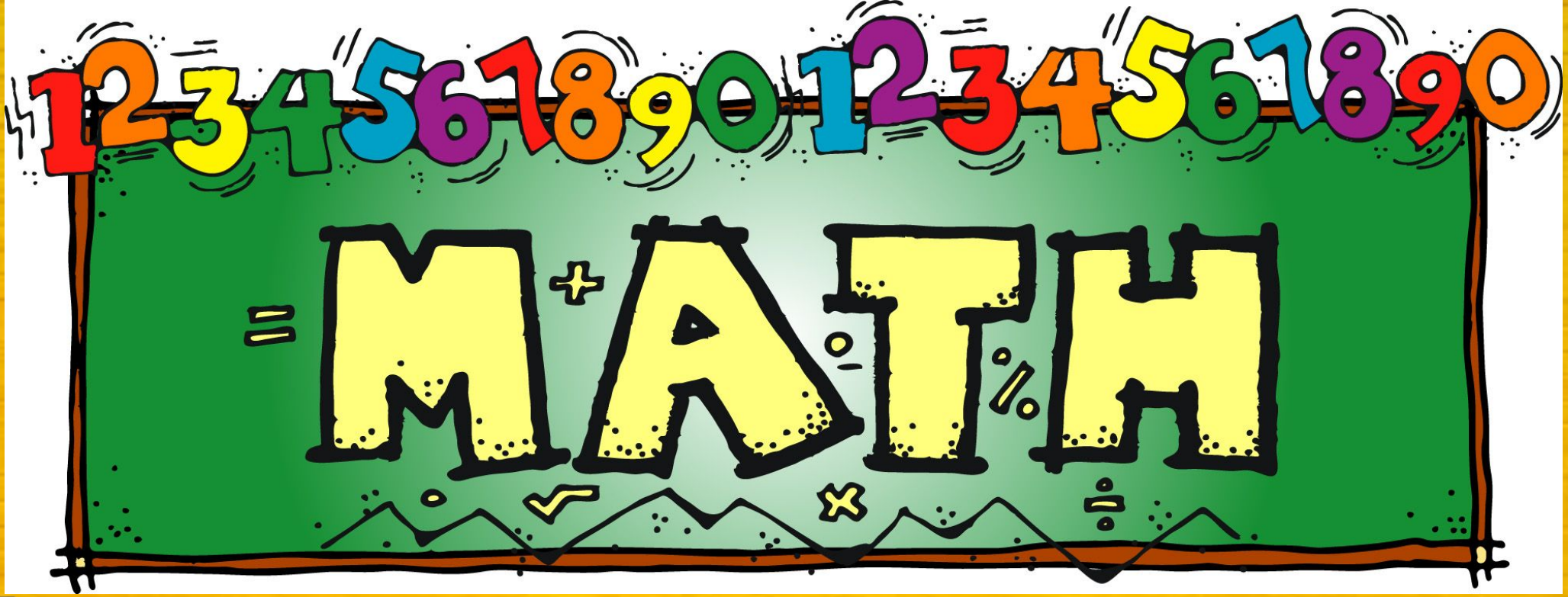

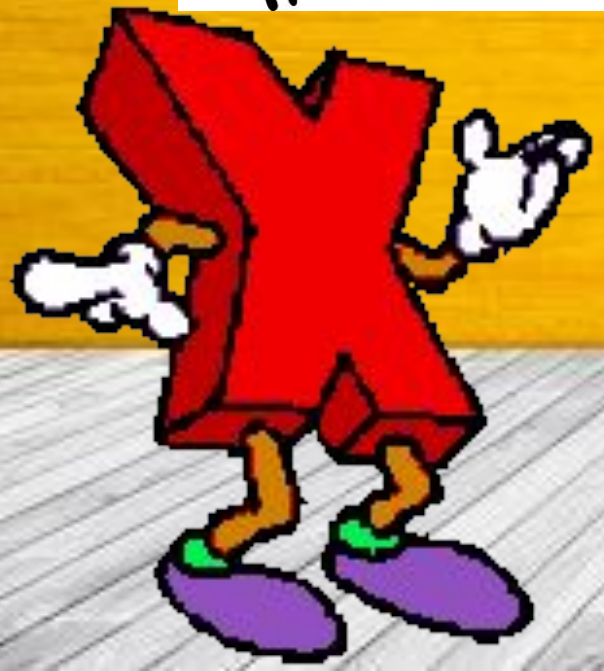

Ms. Rana

2021/2022

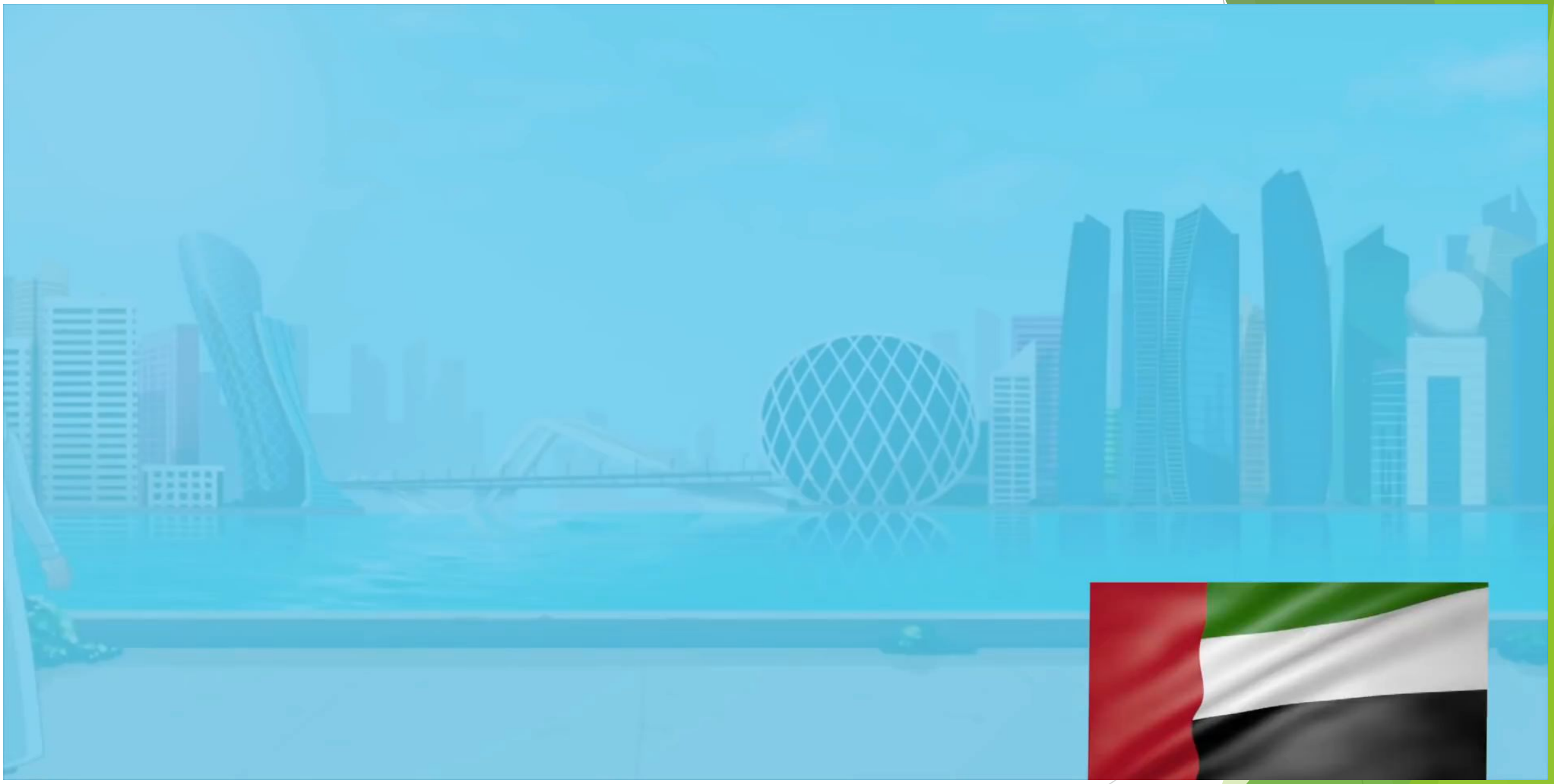

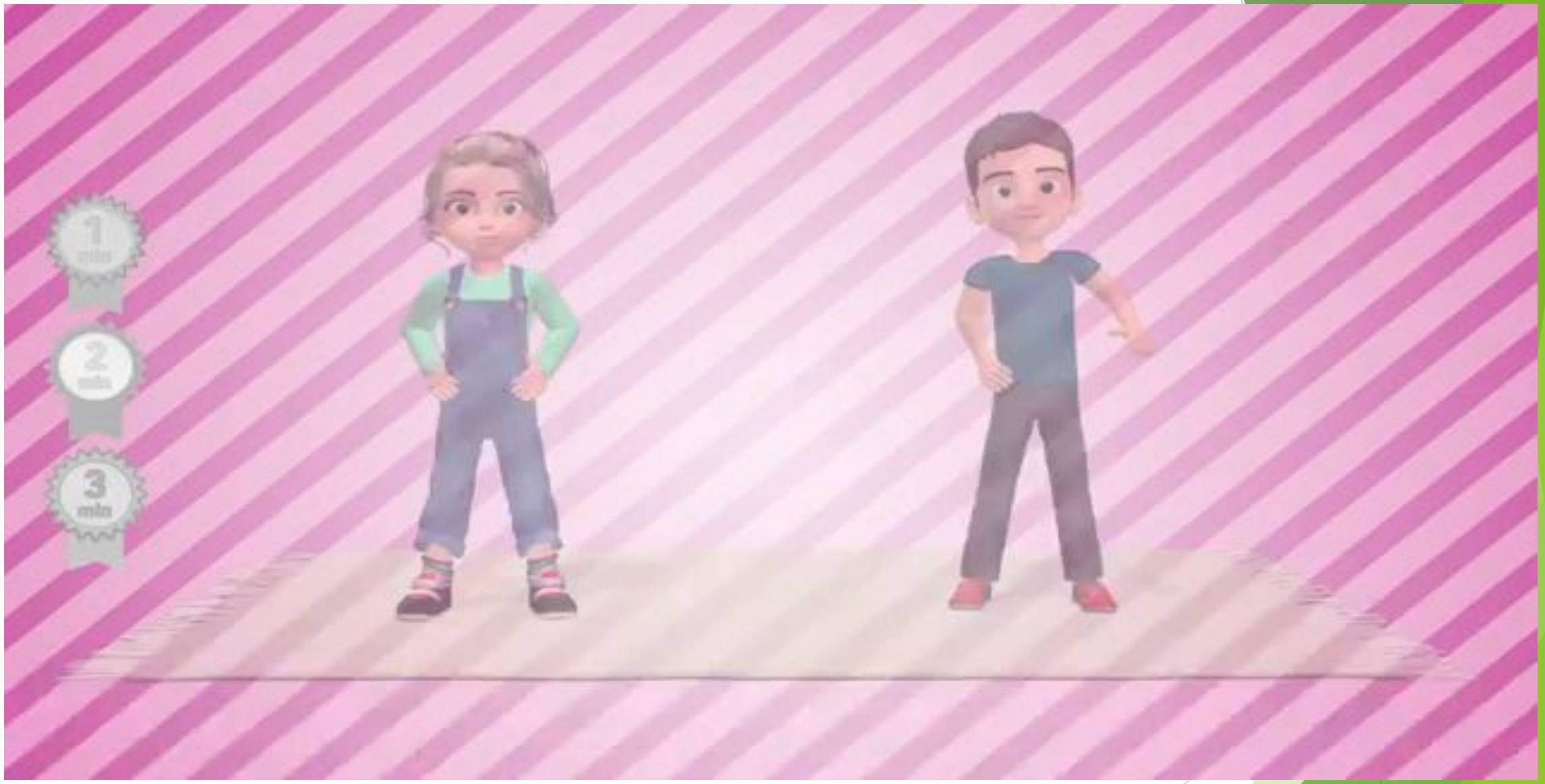
1
2
3
min

Class rules And E-Class rules :

-Ask for permission before you talk/
Ask for permission before youTurn on your microphone.

- No, shouting out/ Turn off your microphone
- Respect your teacher and your classmates.
- Challenge yourself you can do it !

LESSON 2-2

Round Multi-Digit Numbers

Lesson 2

Jen.

Learning Outcome

By the end of this lesson you will be able to:

- I can round numbers to the nearest 10 and 100.

Basic facts

Answers

20 - 10 = 10

2 + 9 = 11

100 + 1 = 101

Counting

- Count skipping by 3:
- 3,……..,21

Reading Numbers

- Read The Following Numbers:
- 84
- 62
- 157

Problem of the day

Layan had 15 toys she gave Meera 3 toys, How many toys does she now have?

Answer

15 - 3 = 12

Vocabulary

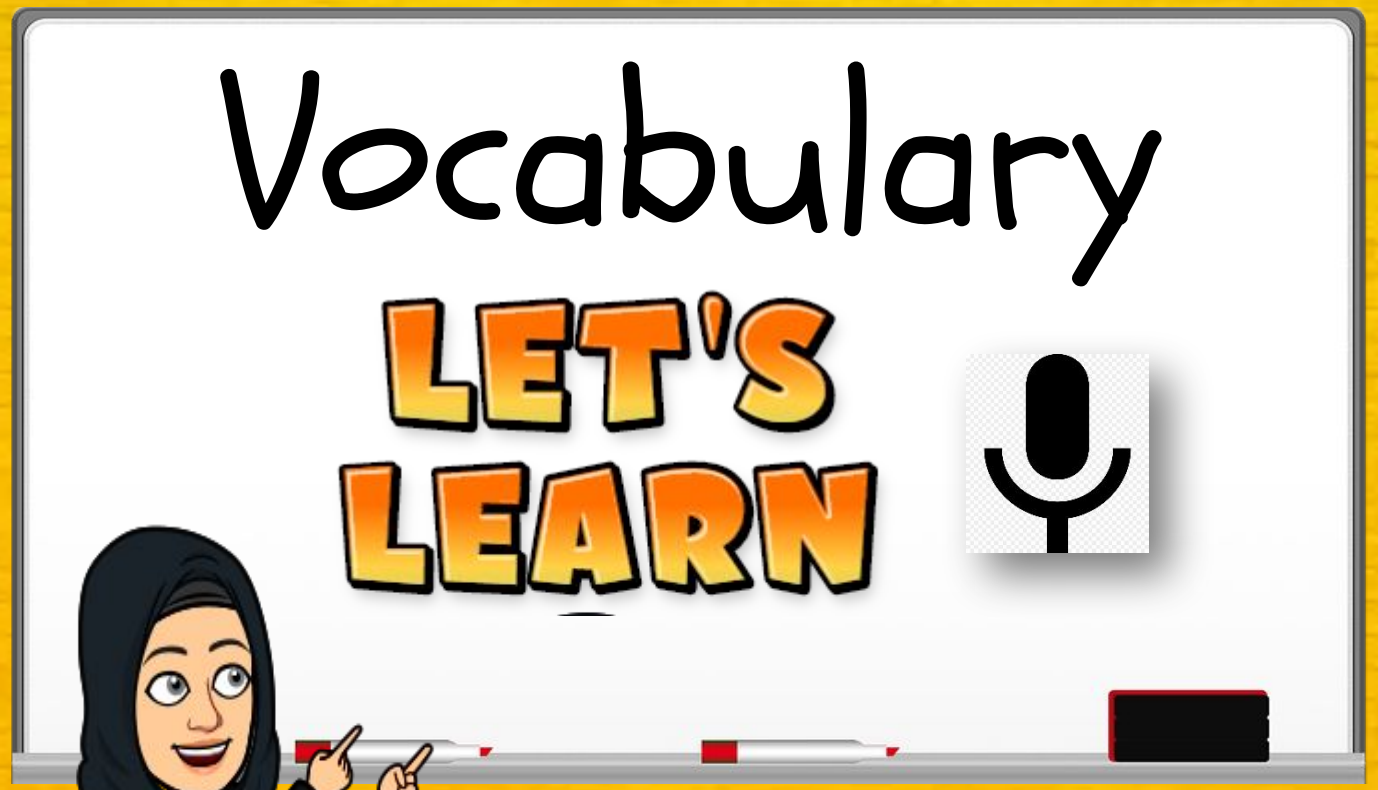

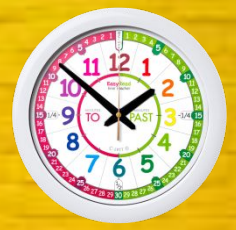

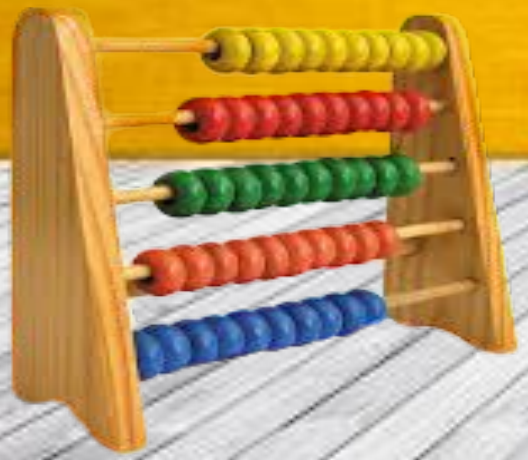

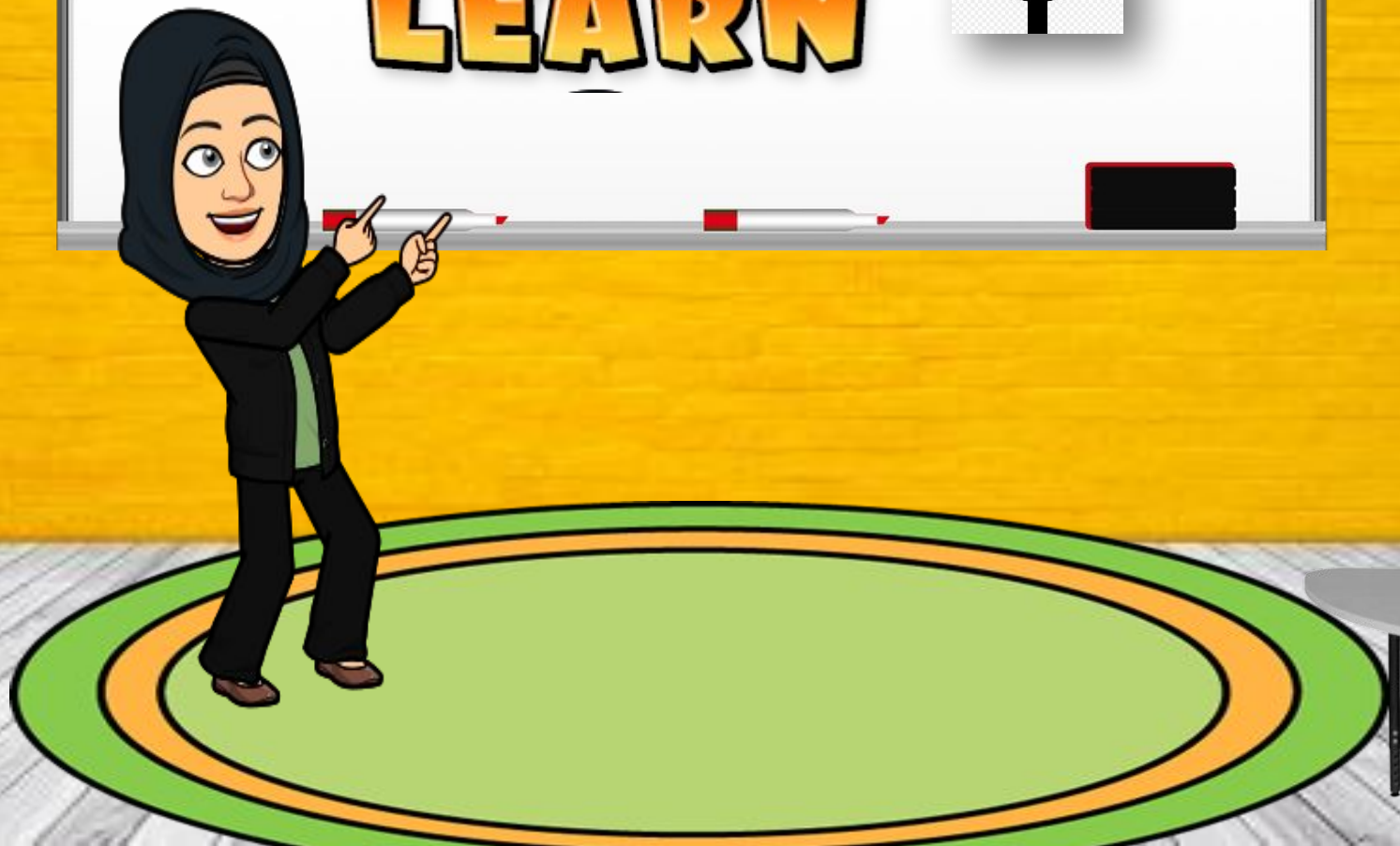

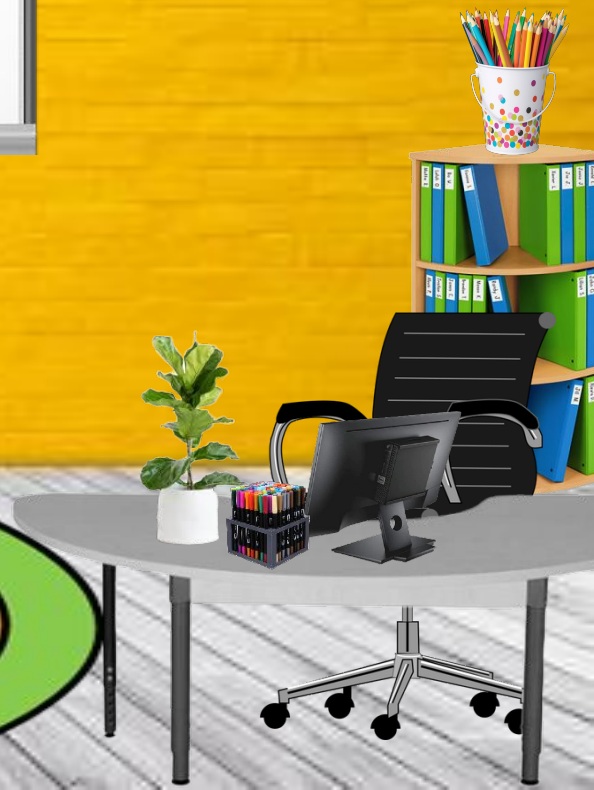

Vocabulary Reminder

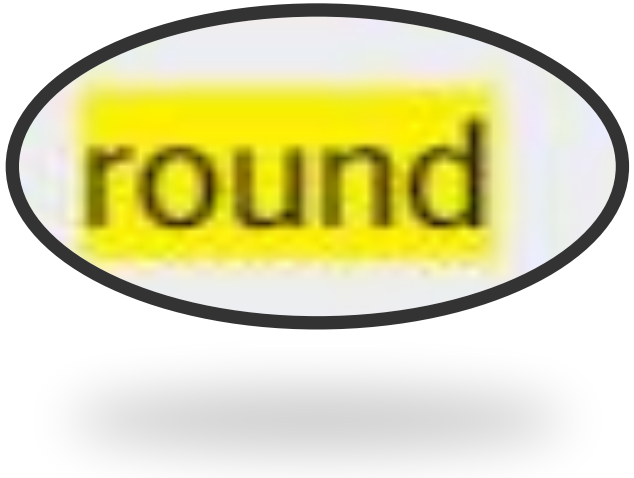

Review

ADDITION
Commutative
Property of Addition
4 + 5 = 9
5 + 4 = 9
4 + 5 = 5 + 4
9 = 9
Identity
Property of Addition
3 + 0 = 3
Associative
Property of Addition
(2 + 5) + 4 = 11
2 + (5 + 4) = 11
(2 + 5) + 4 = 2 + (5 + 4)

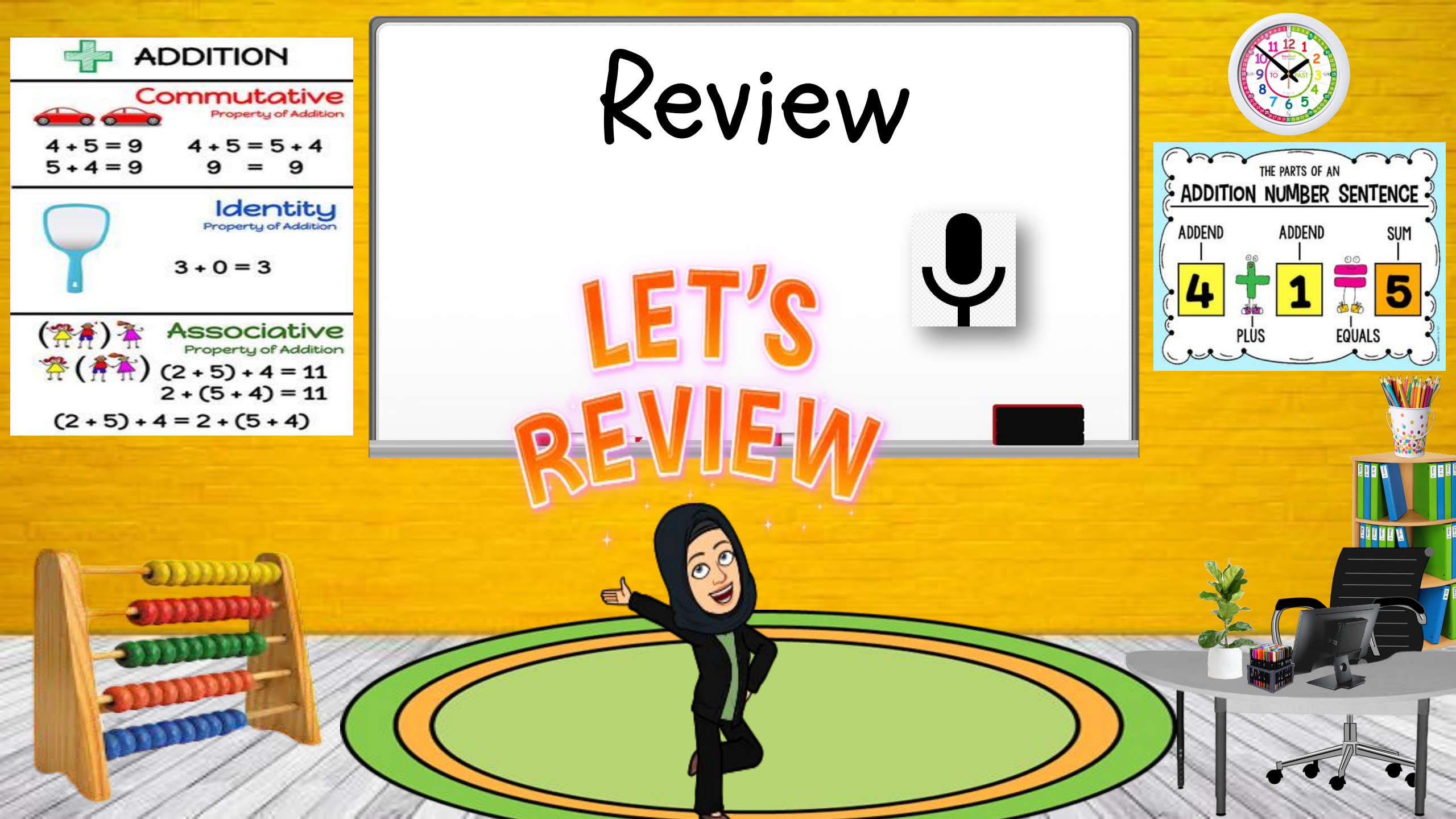

THE PARTS OF AN
ADDITION NUMBER SENTENCE
ADDEND
ADDEND
SUM
4
1
5
PLUS
EQUALS

LET'S
REVIEW

Review

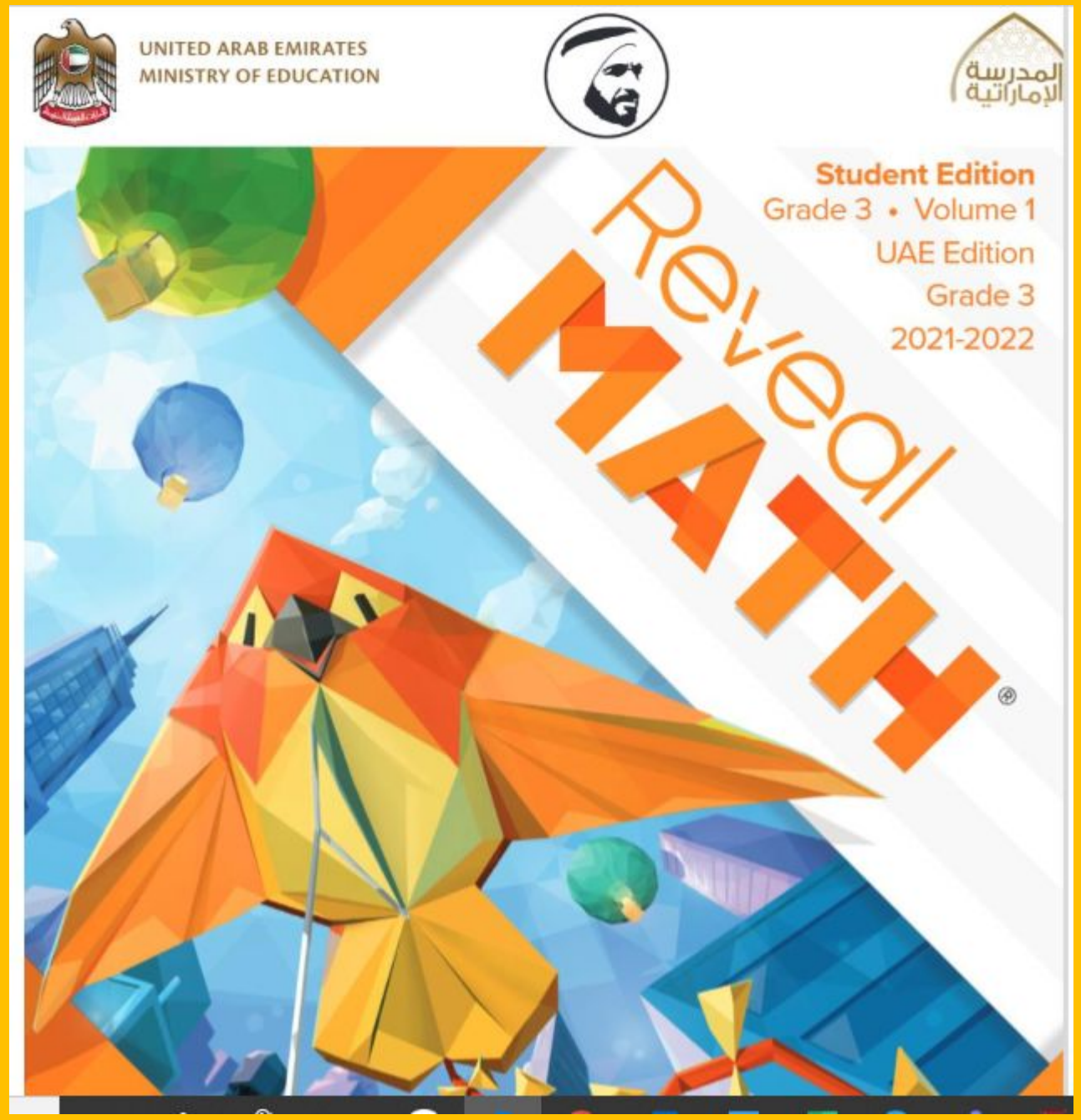

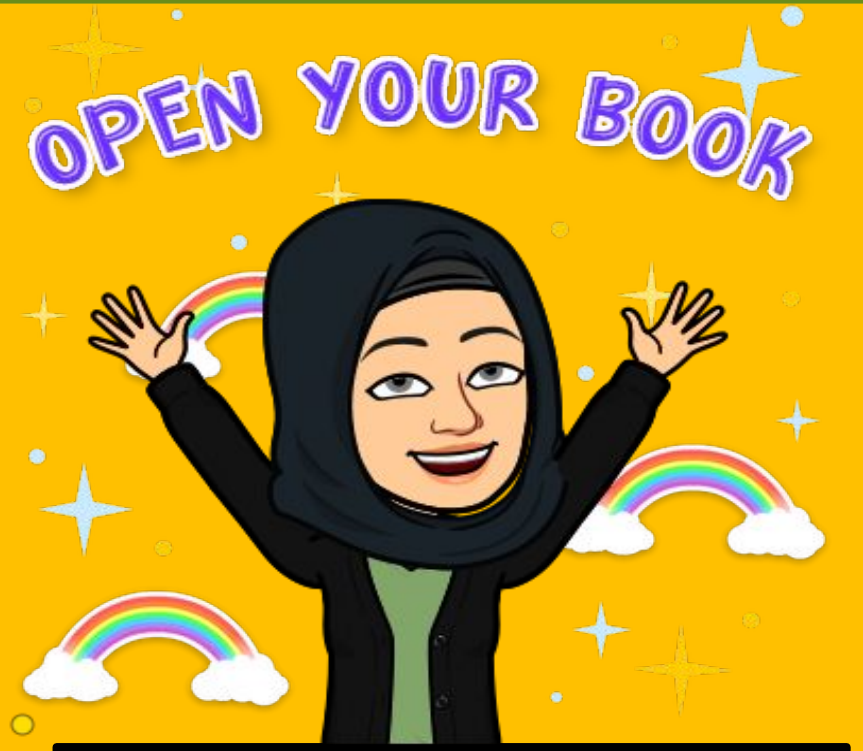

How many digits in 7654?

Page 38-41

Al Diwan

http://elib2.moe.gov.ae

Thinking question

- What is the answer? Round to nearest 10

234

Students will watch a Youtube video

Learn

About how many blocks are there?

You can round to describe about how many.

When you **round** to the nearest 10 or 100, you determine a ten or a hundred that is close to the original number.

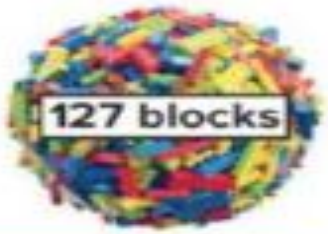

One Way Use a number line to round.

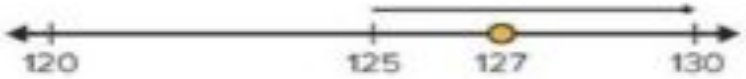

Round to the nearest 10.

127 is to the right of the halfway point. It rounds to 130.

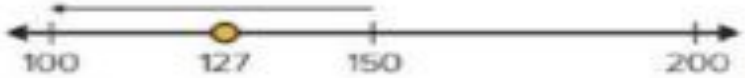

Round to the nearest 100.

127 is to the left of the halfway point. It rounds to 100.

Another Way Use place value to round.

Round to the nearest 10. 12**7**

If the digit in the ones place is 5 or greater, round up. 130

Round to the nearest 100. 1**2**7

If the digit in the tens place is less than 5, round down. 100

You can round to make a number easier to work with when an exact number is not needed.

Math is... Choosing Tools

Why is a number line helpful for rounding?

8

You can round to make a number easier to work with when an exact number is not needed.

Math is... Choosing Tools

Why is a number line helpful for rounding?

Work Together

Ellie rounds 255 to 260. Carter rounds 255 to 300. Why are their rounded numbers different?

255 to the nearest ten.

255 to the nearest hundred.

On My Own

MATH REPLAY | GO ONLINE

Name _____

Use a number line to round.

1.

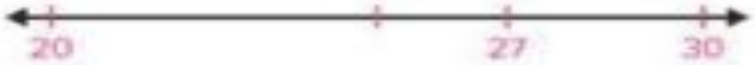

Round 27 to the nearest 10.
   30

2.

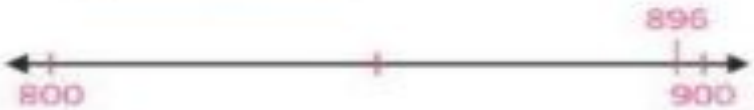

Round 896 to the nearest 10.
   900

Use place value to round.

3. Round 48 to the nearest 10.
   50

4. Round 273 to the nearest 10.
   270

Use a number line to round. Show your work.

5. Round 436 to the nearest 100.

6. Round 672 to the nearest 100.

436 rounded to the nearest 100 is 400.

672 rounded to the nearest 100 is 700.

Critical Thinking Question

8. A number rounded to the nearest 10 is 240. What number could it be? 235

Exit Ticket

Name _____

1. What is 115 rounded to the nearest 10?

   A. 100 B. 110

   C. 120 D. 200

2.

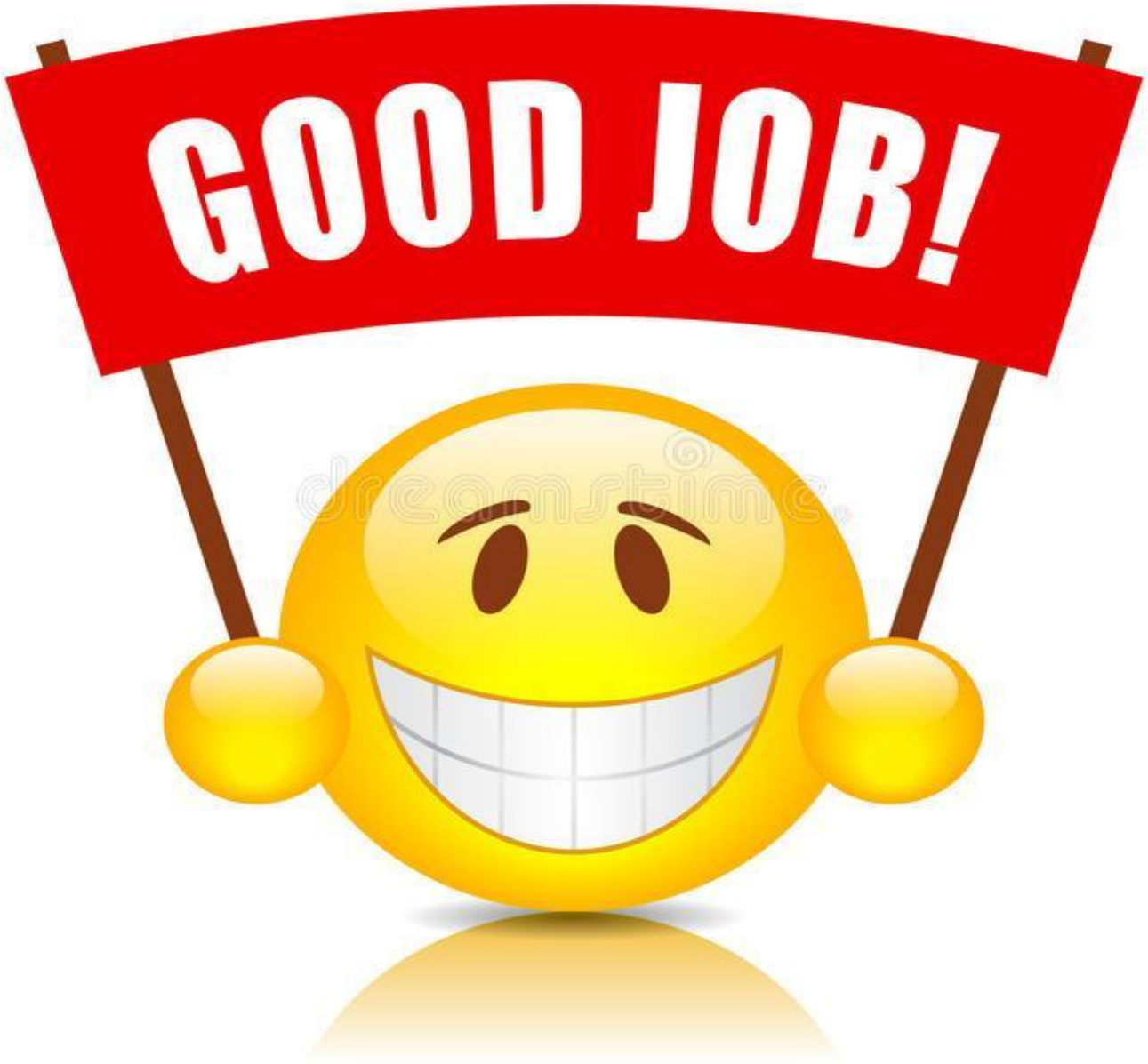

What is 463 rounded to the nearest 100?

   A. 400 B. 460

   C. 470 D. 500

GOOD JOB!

MATH ENRICHMENT

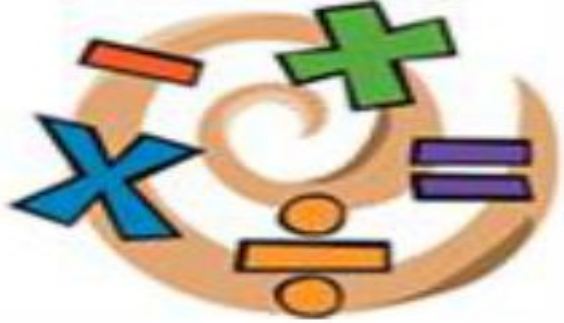

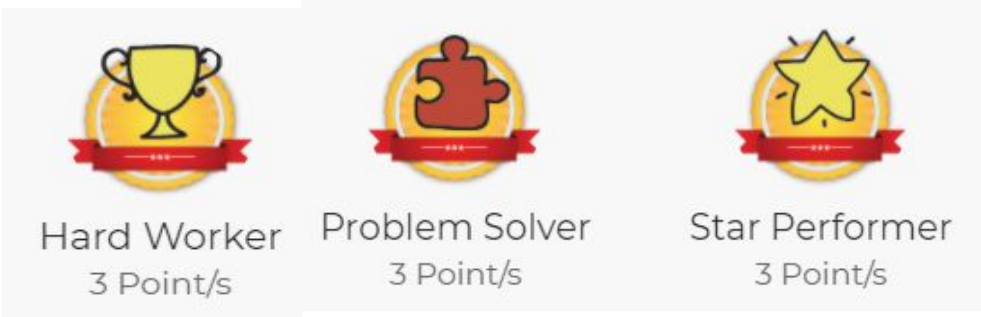

PRACTICE

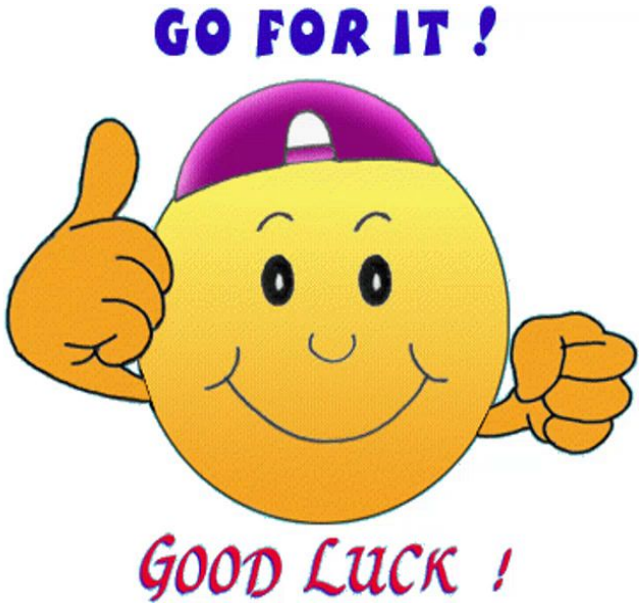

LMS

Math Games

الإمارات
THE EMIRATES

برنامج محمد بن راشد للتعلم الذكي
Mohammed Bin Rashid Smart Learning Program

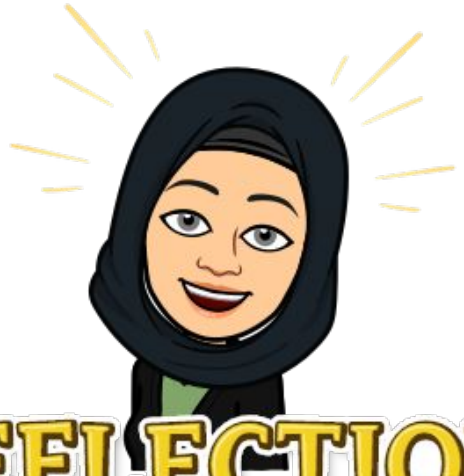

REFLECTION ON LEARNING

How well did you get it?

Respond in the meeting chat

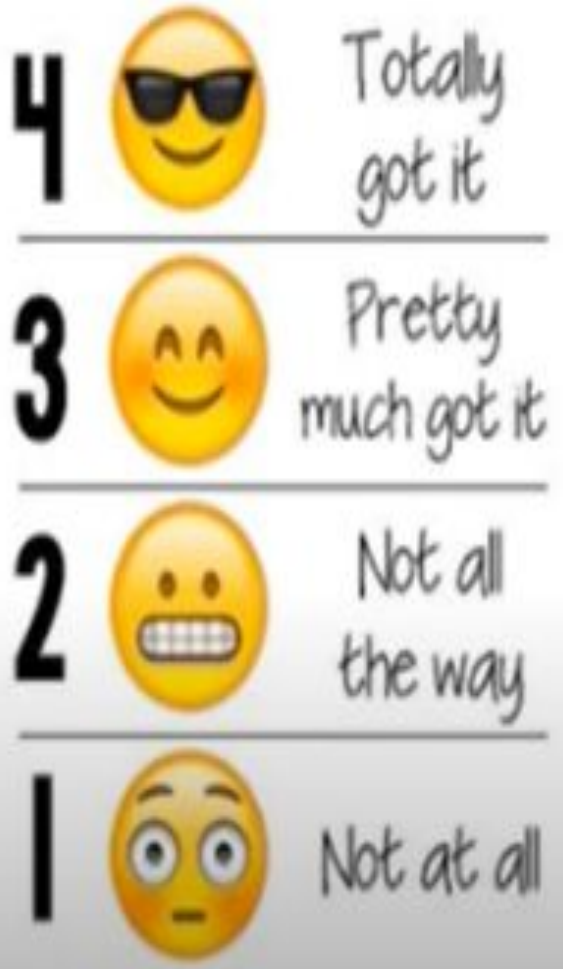

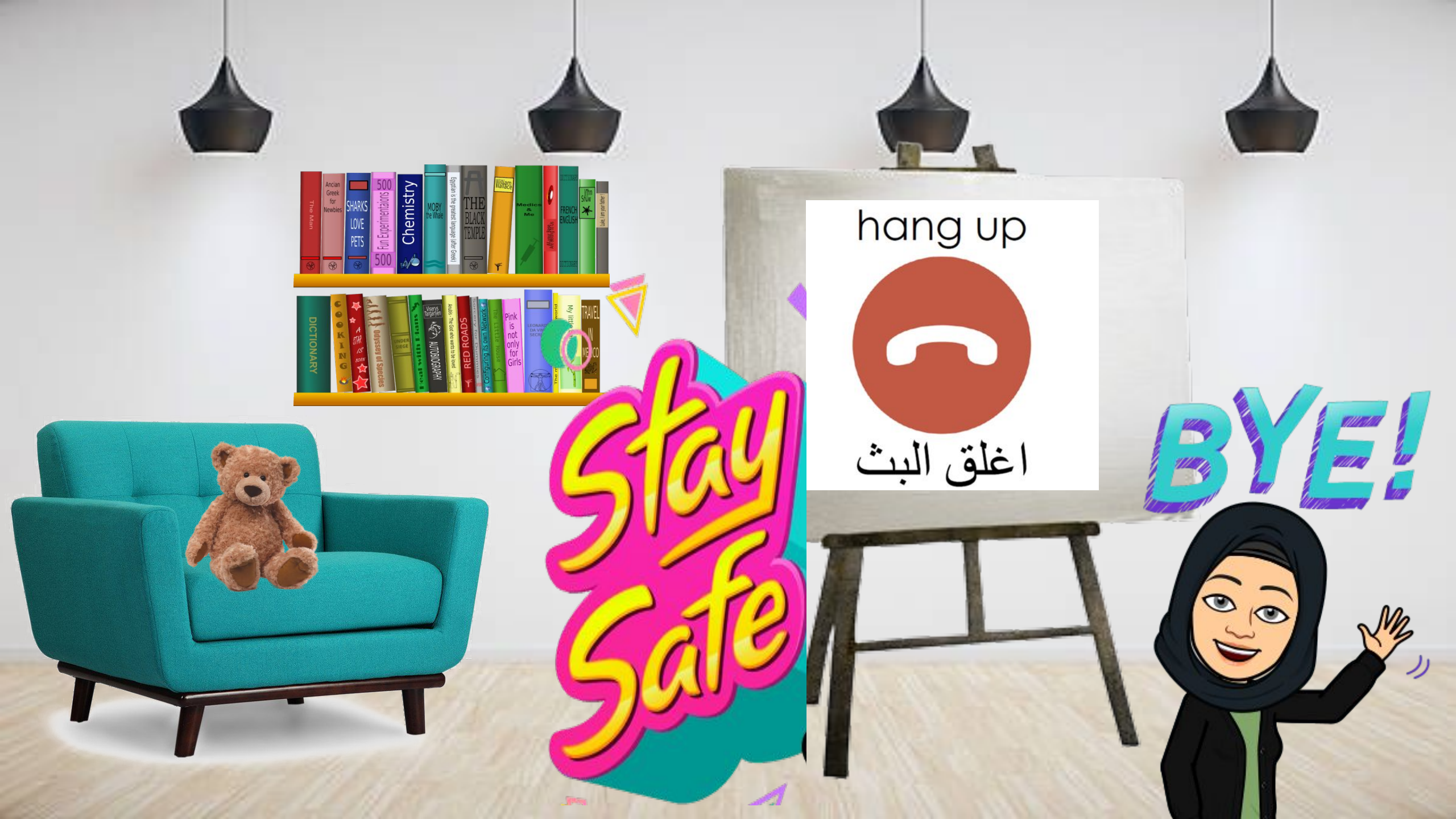
hang up
اغلق البث
Stay Safe
BYE!